Using data set 10, how many males were from town A?

27

Using data set 9, find the range of the ages of the people at the party

76

Using data set 11, how many people visited the supermarket less than 3 times?

31

Using data set 10, what was the range of weights in kg of males from town B?

11

46

Using data set 11, how many people visited the supermarket more than once but less than 5 times?

59

Using data set 11, how many people visited the supermarket at least once?

Using data set 10, what was the median weight in kg of males from town B?

Using data set 10, what was the median weight in kg of males from town A?

24.7

2.39

Using data set 11, what was the lower quartile number of visits?

Using data set 9, find how many people at the party were over 40 years old

Using data set 10, how many males were from town B?

More resources from www.mathssite.com

More resources from www.mathssite.com

Using data set 11, what was the modal number of visits?

45

Using data set 12, how many frames of snooker took more than 30 minutes to complete?

13

Using data set 11, how many people visited the supermarket at least than 3 times?

63

Using data set 12, how many frames of snooker took more than 20 minutes to complete?

26

Using data set 10, what was the range of weights in kg of males from town A?

25

Using data set 11, what was the mean number of visits?

9

Using data set 10, what was highest weight in kg of males from town B?

109

Using data set 8, find the total number of alligators in the survey

12

Using data set 8, find the number of alligators between 160 cm and 180cm in length

23.3

Using data set 12, an extra 4 frames were recorded, each of which took between 30 and 60 minutes. What was the mean time in minutes for all of the frames?

60

40

GCSE Foundation Level Data 1 & 2 Supplementary information

Data set 1

Mehreen did a survey about the pets that her friends own. She put the results is a 2 way table.

	Pet	No pet	Total
Boy	7	10	
Girl	15	18	

Data set 2

The table shows the type of studies of a group of students.

	Science	Humanities	Arts	Total
Female	22		23	74
Male				
Total	45	57		165

Data set 3

This survey shows how many times a group of people visited Asdi supermarket in September:

24	11	20	1	19	19
23	25	12	9	18	14
25	6	15	12	7	11
5	2	15	9	16	15

Score	frequency
1 - 5	
6 – 10	
11 – 15	
16 – 20	
21 - 25	

Data set 4

Envelopes arriving one day at Hoseph Jamberlain College were measured. The widths, in cm, were as follows:

11.8	10.3	20.5	15.4	19.2
17.0	22.7	12.8	9.7	18.9
20.4	8.1	15.9	12.2	20.6
6.9	10.0	11.3	10.0	16.1

Score	frequency
$5 \leq w < 10$	
$10 \leq w < 15$	
$15 \leq w < 20$	
$20 \leq w < 25$	

More resources from www.mathssite.com

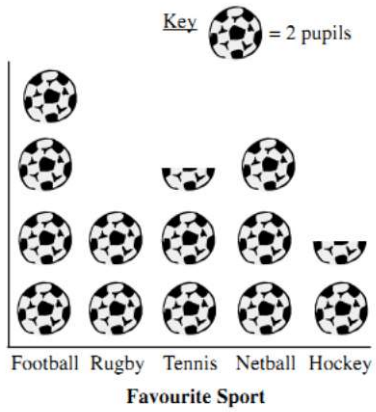

Data set 5

The pupils in a class at a secondary school were asked what their favourite sport was. A pictogram was shown of the results.

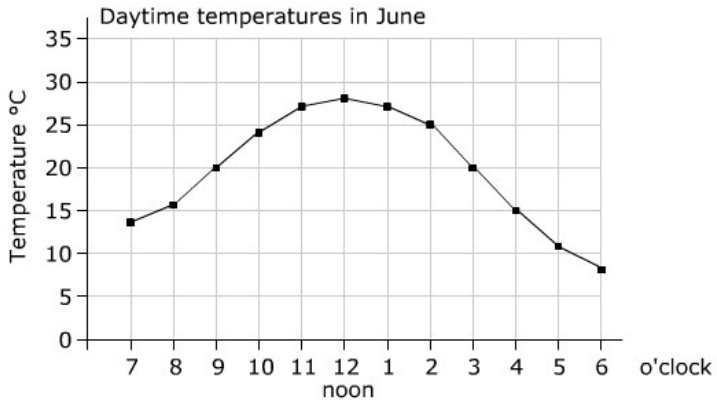

Data set 6

The graph shows the temperature over one day in June.

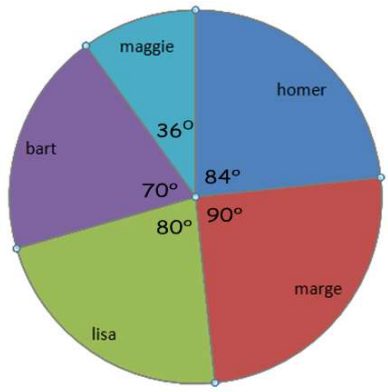

Data set 7

A group of 180 people were asked which was their favourite Simpsons family character. A pie chart was drawn of the results.

More resources from www.mathssite.com

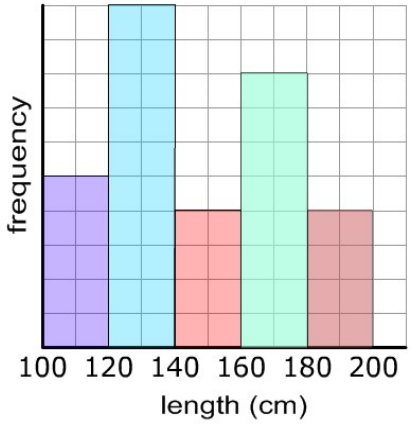

Data set 8

The histogram shows the lengths of alligators found in a river in Australia.
There are 50 alligators between 120 cm and 140 cm in length.

Data set 9

The stem and leaf diagram shows the ages of people at a party.

1	3	4	8	8	9				
2	0	1	2	2	4	6	6	6	8
3	1	1	2	2					
4	2	3	6						
5	1	8	9						
6	5	9							
7	6								

Key: 1 | 3 = 13 years

Data set 10

The stem and leaf diagram shows the weights of two groups of male 20 year olds, from towns A and B.

Town A							Town B							
		5	1	0	0	6	2	2	3	4				
			6	4	2	7	1	7	8	9				
	7	7	6	5	1	8	0	4	4	4	6			
	9	8	7	4	0	9	0	2	3	5	5	9		
6	4	2	2	2	1	10	2	3	3	4	6	6	7	9

Key: 7 | 5 = 75 kg

More resources from www.mathssite.com

Data set 11

A group of people were asked the question: "How many times did you shop at the supermarket last week?" Their responses are summarised in the table:

Number of visits	frequency
0	3
1	4
2	5
3	6
4	2
5	3

Data set 12

The time it took to complete a frame of snooker at a tournament was recorded as follows:

Time taken (minutes)	frequency
$0 < t \leq 10$	10
$10 < t \leq 20$	18
$20 < t \leq 30$	17
$30 < t \leq 60$	14

More resources from www.mathssite.com